JEU DES PATTES ET DES TÊTES… etc

ENIGME 1

Dans la cour de la ferme, il y a des poulets et des cochons.

J'ai compté 5 têtes et 14 pattes.

Combien y a-t-il de poulets ? _____

Combien y a-t-il de cochons ? _____

ENIGME 2

Sur la route du Caire, le long du Nil, j'ai croisé un troupeau de chameaux à 2 bosses et de dromadaires à 1 bosse.

Il y avait 12 bêtes et j'ai compté 15 bosses.

Combien y avait-il de chameaux ?

_____

ENIGME 3

J'ai cueilli 7 trèfles et j'ai compté 22 feuilles !

Combien de trèfles à 3 feuilles ?

_____

Combien de trèfles à 4 feuilles ?

_____

JEU DES PATTES ET DES TÊTES… etc

ENIGME 4

Sur un sapin de Noël, il n'y a que des étoiles à 5 ou 6 pointes.

J'ai compté 9 étoiles et 51 pointes !

Combien d'étoiles à 5 pointes ? _____

Combien d'étoiles à 6 pointes ? _____

ENIGME 5

20 créatures, 32 yeux !

Toutes les créatures ont 2 yeux sauf les cyclopes qui en ont 1 seul.

Combien y a-t-il de cyclopes ? _____

ENIGME 6

C'est l'horreur ! Ma chambre est envahie par 15 bestioles et 104 pattes ! Que des araignées à 8 pattes et des fourmis à 6 pattes !

Combien de chaque ?

_____ araignées et _____ fourmis.

ENIGME 6

ENIGME 1

ENIGME 2

ENIGME 3

ENIGME 4

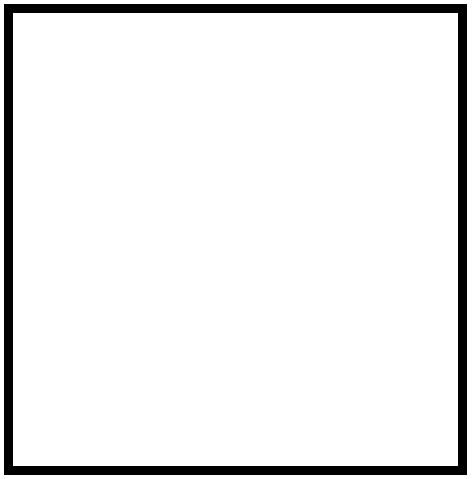

ENIGME 5